Name _____ Date _____

3-Dimensional Shapes

Two-dimensional shapes have length (l) and height (h). Three-dimensional shapes have length (l), height (h), and width (w). Below are some of the most common three-dimensional shapes. Draw a picture and label the correct 2-dimensional shape.

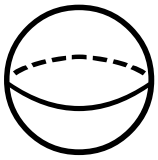 sphere		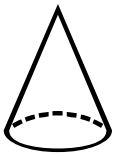 cone	
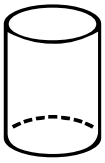 cylinder		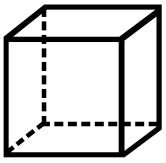 cube	
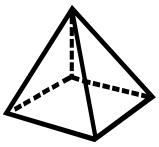 pyramid		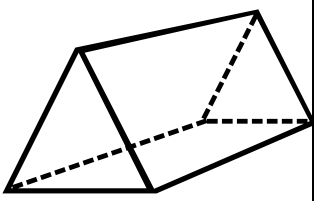 triangular prism	
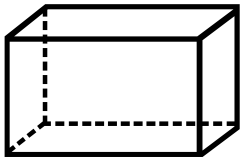 cuboid, rectangular prism		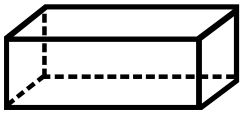 cuboid, rectangular prism	